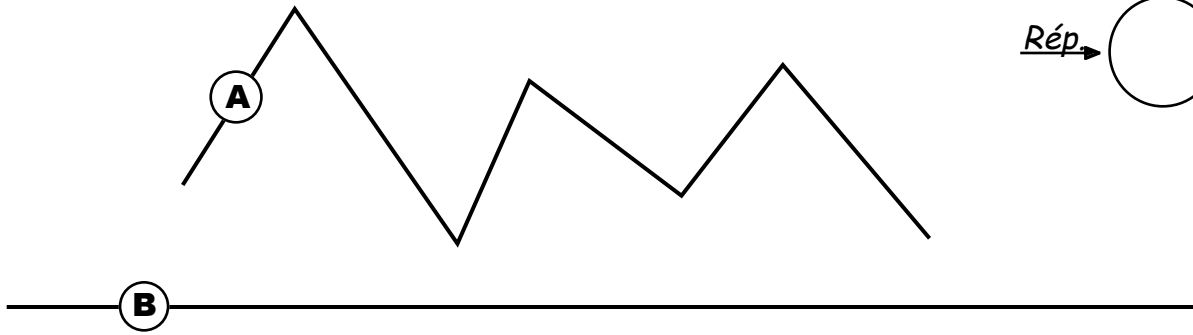
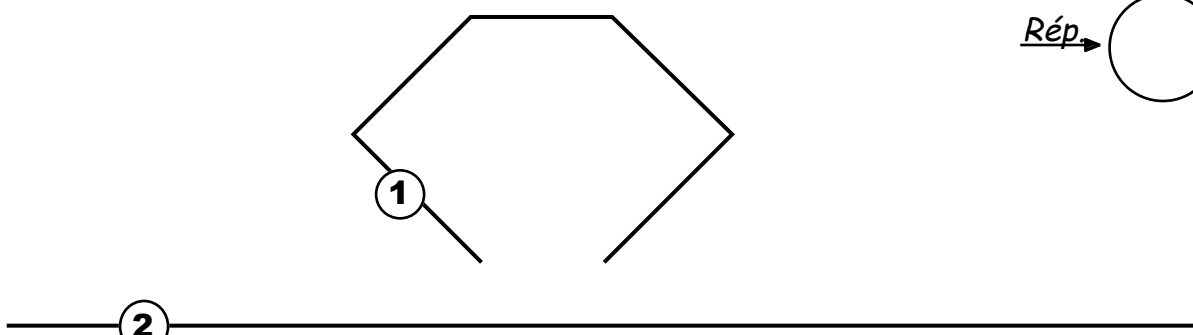


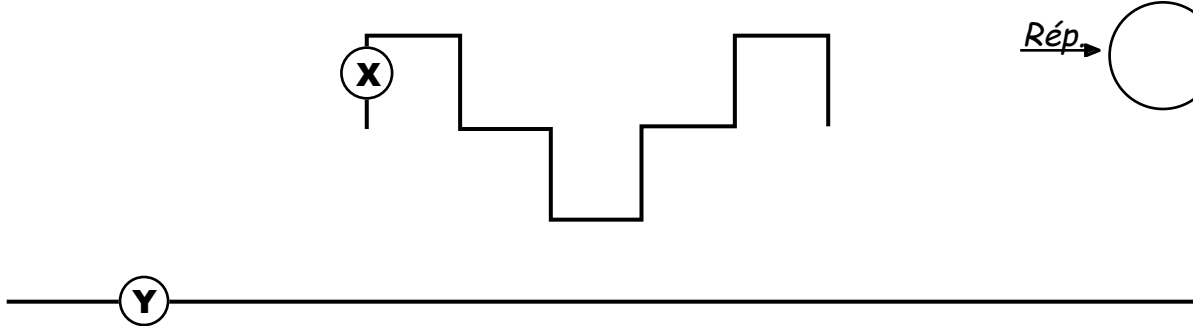
Plus long ? Plus court ?



A zigzag line labeled 'A' and a straight line labeled 'B' are shown. To the right, there is a circle with the word 'Rép.' and an arrow pointing to it.

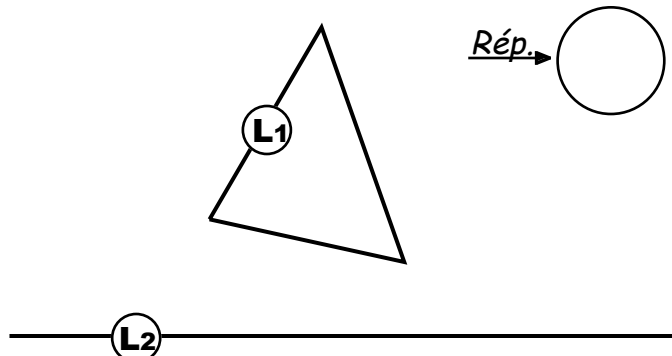


A pentagon labeled '1' and a straight line labeled '2' are shown. To the right, there is a circle with the word 'Rép.' and an arrow pointing to it.



A stepped line labeled 'X' and a straight line labeled 'Y' are shown. To the right, there is a circle with the word 'Rép.' and an arrow pointing to it.

Dans chacun des cas, laquelle des deux lignes est la plus longue ?



A triangle labeled 'L1' and a straight line labeled 'L2' are shown. To the right, there is a circle with the word 'Rép.' and an arrow pointing to it.