L'ombre des cimes

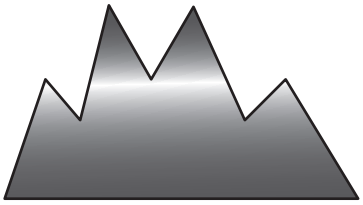

A

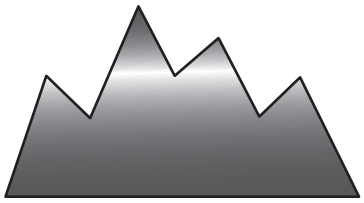

B

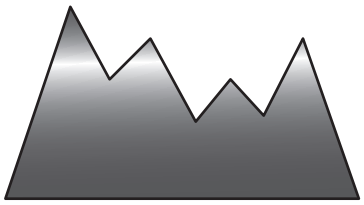

C

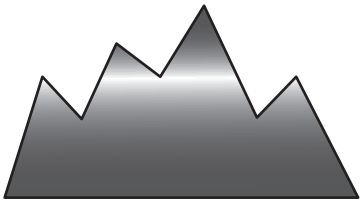

D

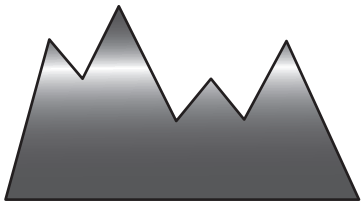

E

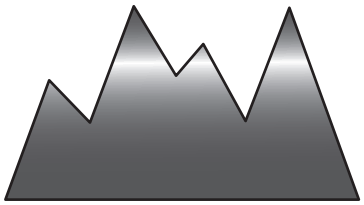

F

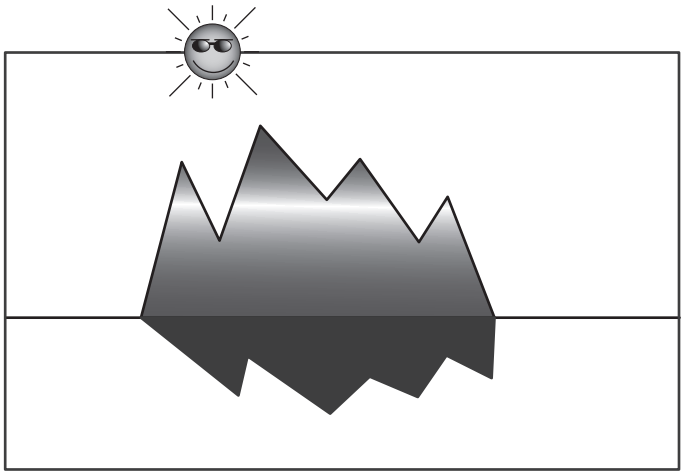

1

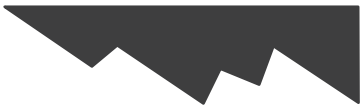

2

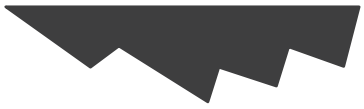

3

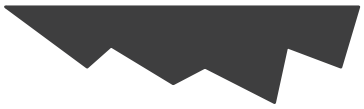

4

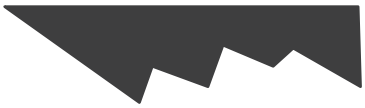

5

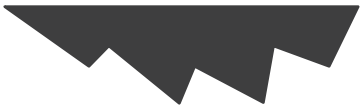

6

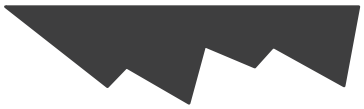

Associe à chaque montagne l'ombre qui lui correspond.